Name_____ Date_____

Treble Clef - Ledger Lines

Ledger lines can be used to extend the upper and lower ranges of a staff.

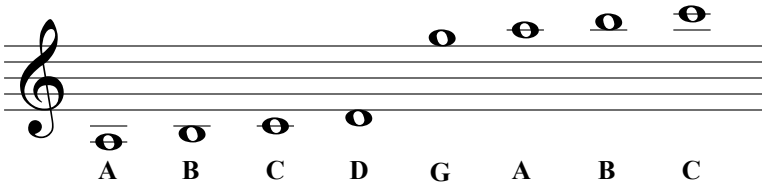

This example includes notes which can be written above and below the treble clef using **ledger lines**.

1.

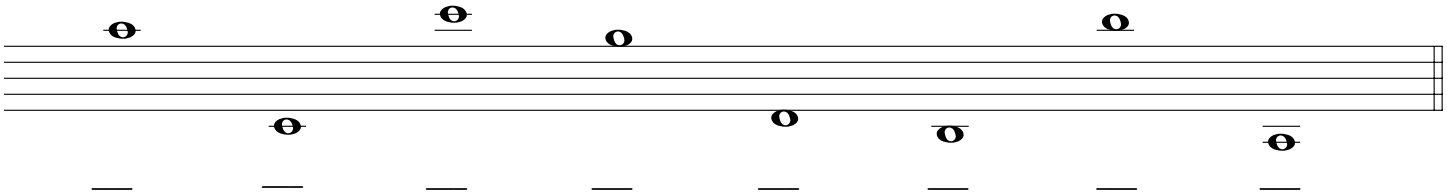

Draw a treble clef at the beginning of the staff and write the letter name of each note.

2.

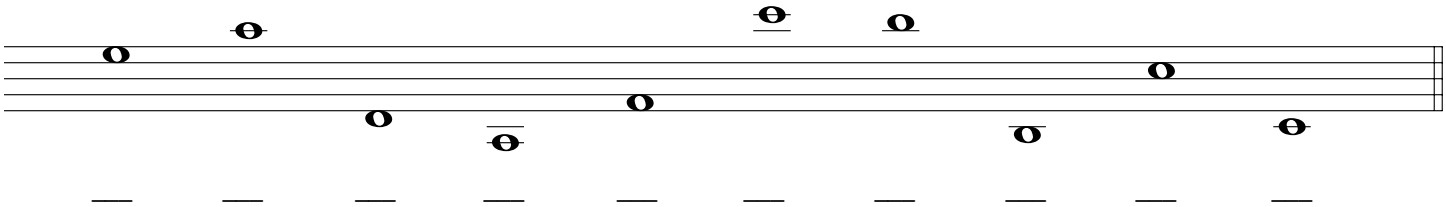

Draw a treble clef at the beginning of the staff and write the letter name of each note.

3. Draw the indicated notes. Use ledger lines to draw the specified number of pitches without duplication.

Example

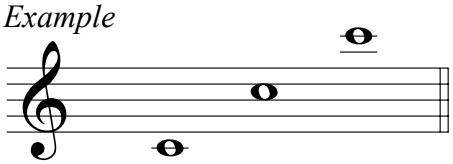

3 Cs

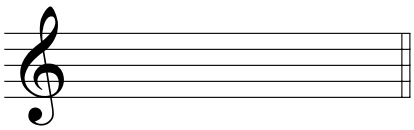

2 Ds

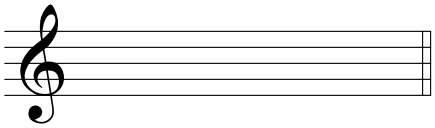

3 As

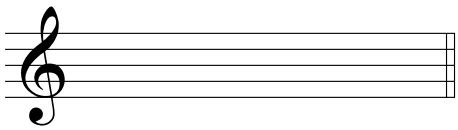

2 Es

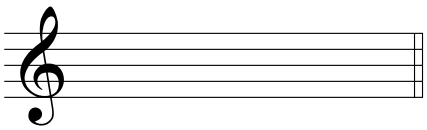

2 Fs

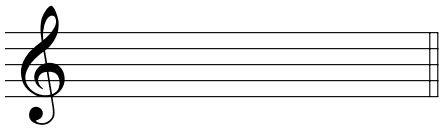

3 Bs

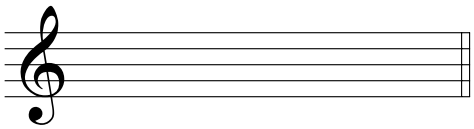

2 Gs

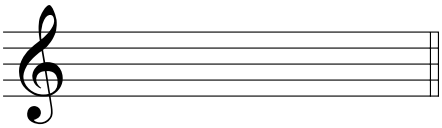

3 Cs

Finale® Worksheets, Copyright © 2009 by MakeMusic, Inc.
MakeMusic grants permission to duplicate this worksheet for non-profit, educational use only, provided each copy includes this copyright notice.
Copies may not be sold or included in any materials offered for sale to the general public.

Name_____ Date_____

Musical Words - Treble Clef II

Each group of notes spells a word.
Write the word that each group spells.

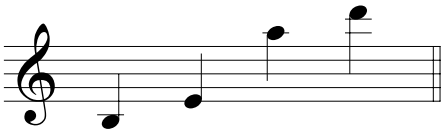

Example

B E A D

1

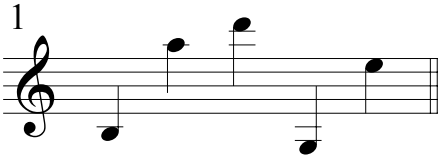

___ ___ ___ ___ ___

2

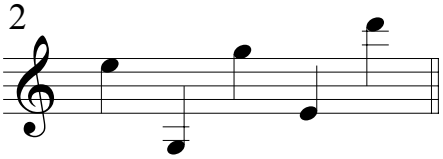

___ ___ ___ ___ ___

3

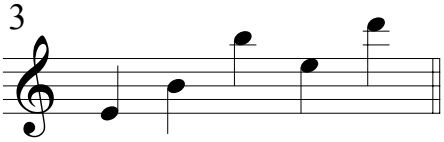

___ ___ ___ ___ ___

4

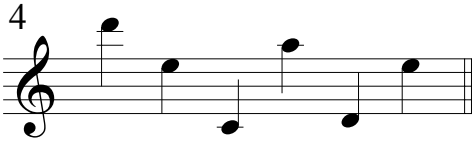

___ ___ ___ ___ ___ ___

5

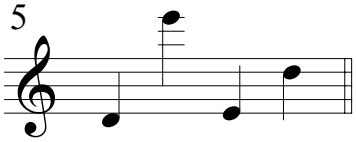

___ ___ ___ ___

6

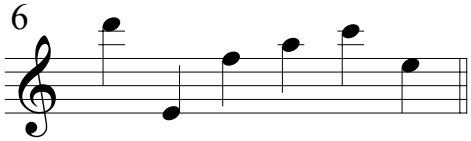

___ ___ ___ ___ ___ ___

7

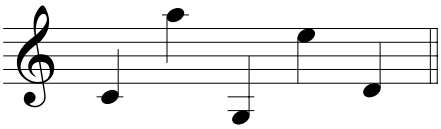

___ ___ ___ ___ ___

8

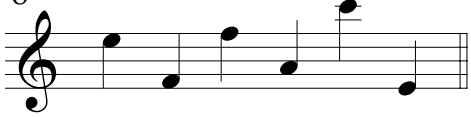

___ ___ ___ ___ ___ ___

9

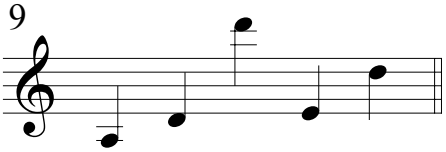

___ ___ ___ ___ ___

10

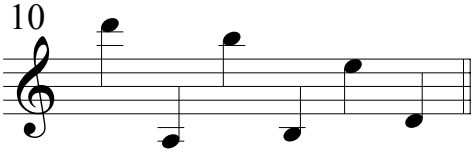

___ ___ ___ ___ ___ ___

11

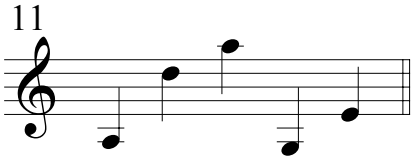

___ ___ ___ ___ ___

12

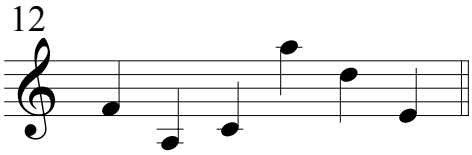

___ ___ ___ ___ ___ ___

13

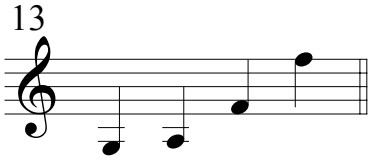

___ ___ ___ ___

14

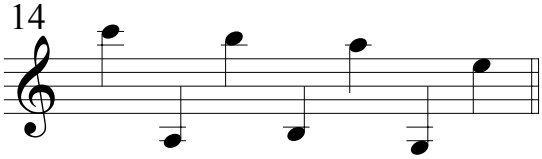

___ ___ ___ ___ ___ ___ ___

15

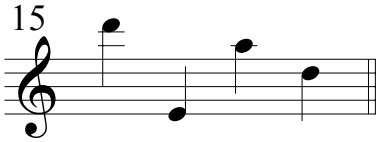

___ ___ ___ ___

16

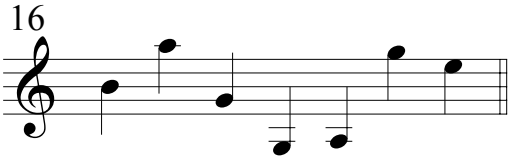

___ ___ ___ ___ ___ ___ ___

17

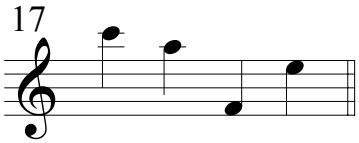

___ ___ ___ ___

18

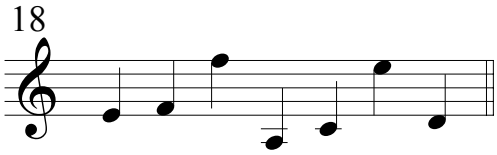

___ ___ ___ ___ ___ ___ ___

Finale® Worksheets, Copyright © 2009 by MakeMusic, Inc.
MakeMusic grants permission to duplicate this worksheet for non-profit, educational use only, provided each copy includes this copyright notice.
Copies may not be sold or included in any materials offered for sale to the general public.